Name:

Division - 9's: Activity 2

Date:

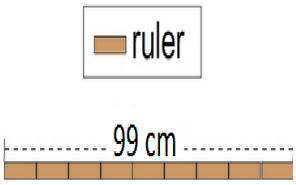

1 How long is each ruler shown in the picture? There are 9 rulers end to end.

A:

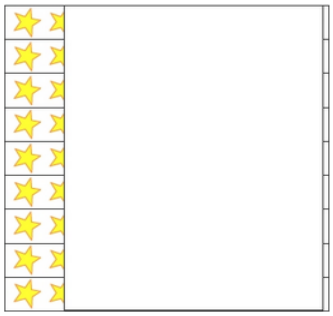

2 There are 81 stars, in 9 rows, with the same number of stars in each row. How many stars in each row?

A:

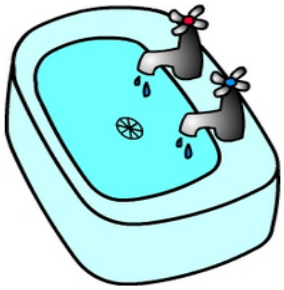

3 The taps dripped at exactly the same rate for 9 days wasting 81 L of water. How much water was wasted each day?

A:

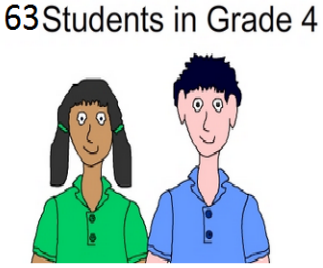

4 The 63 students in grade 4 are asked to stand in 9 equal lines. How many students in each line?

A:

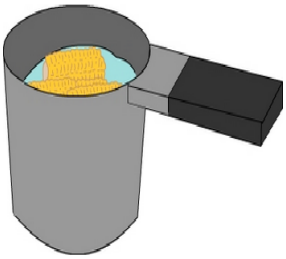

5 81 corn cobs need to be boiled for the school fete. If 9 are boiled at a time, how many pots of corn need to be boiled?

A:

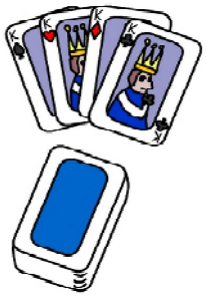

6 63 cards are dealt to 9 people. Each person receives a card in turn until there are no cards left. How many cards will each person receive?

A:

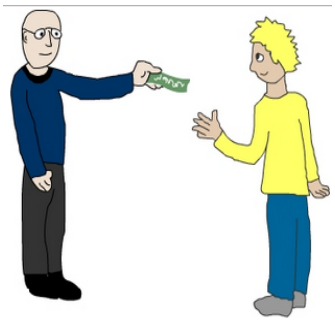

7 Share $78 between 9 people. How much will each person get?

A:

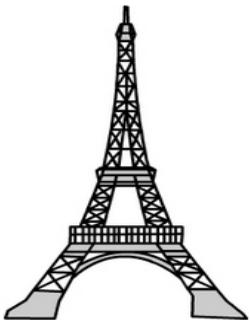

8 The lift to the top of the Eiffel Tower can only take 9 adults. How many times must the lift be used to take 99 adults to the top as quickly as possible?

A:

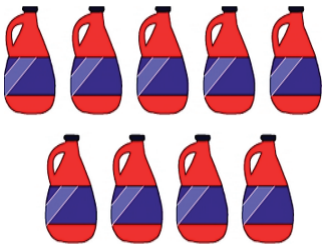

9 The total capacity of all the containers shown is 27 L. What's the capacity of each container?

A:

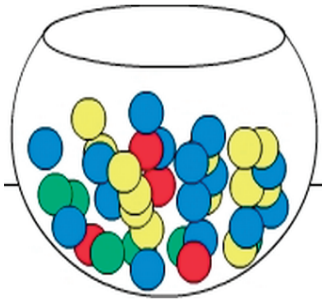

10 There are 45 marbles in a bowl. If 9 children take turns picking out a marble until none are left in the bowl, how many marbles will each child have?

A:

COPYRIGHT STUDYLADDER