Identifying Fractions

Name:

Date:

What fraction of each shape is shaded?

$\frac{\quad}{2}$

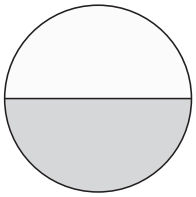

_____ half

$\frac{\quad}{3}$

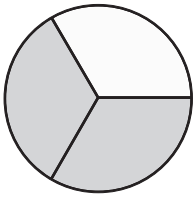

_____ thirds

$\frac{\quad}{4}$

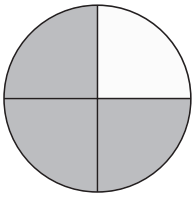

_____ quarters

$\frac{\quad}{5}$

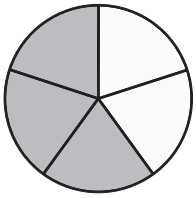

_____ fifths

$\frac{\quad}{6}$

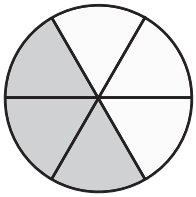

_____ sixths

$\frac{\quad}{7}$

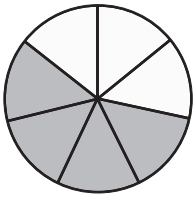

_____ sevenths

$\frac{\quad}{8}$

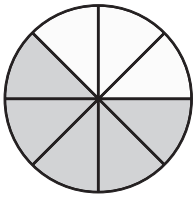

_____ eighths

$\frac{\quad}{9}$

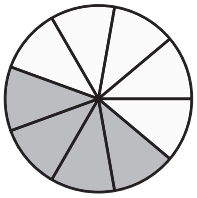

_____ ninths

$\frac{\quad}{10}$

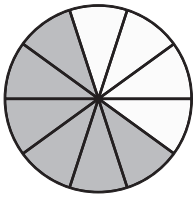

_____ tenths

$\frac{\quad}{12}$

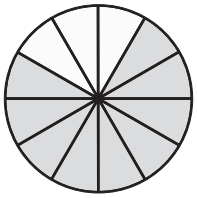

_____ twelfths

What fraction of each shape is shaded?

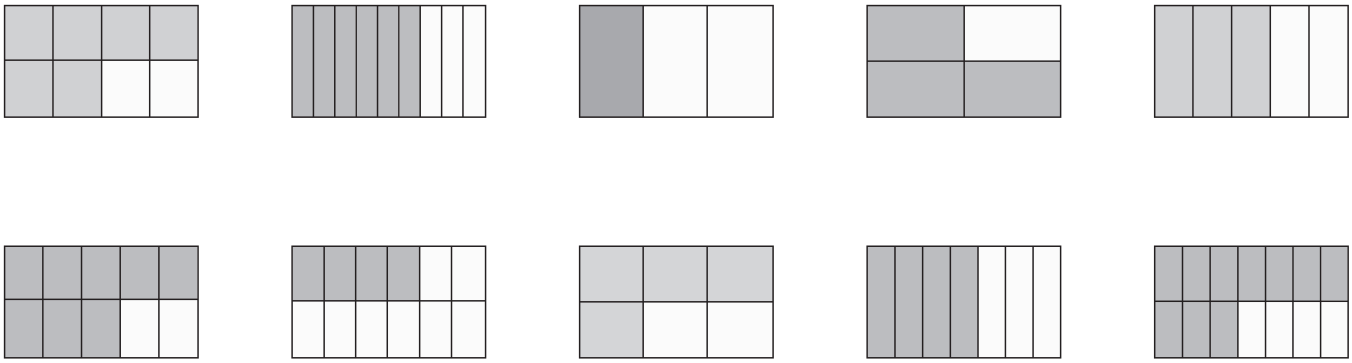

Shade each fraction shown:

$\frac{4}{5}$

$\frac{5}{8}$

$\frac{8}{10}$

COPYRIGHT STUDYLADDER