Name:

Adding to 10 with visual cues - problems

Date:

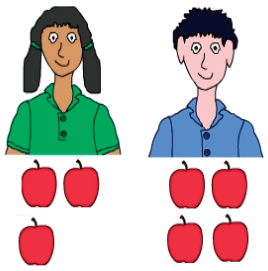

1 Aisha ate 3 apples and Henry ate 4 apples. How many apples did they eat altogether?

A:

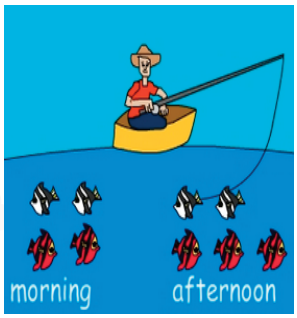

2 Mal caught 4 fish in the morning and 5 fish in the afternoon. How many fish did he catch during the day?

A:

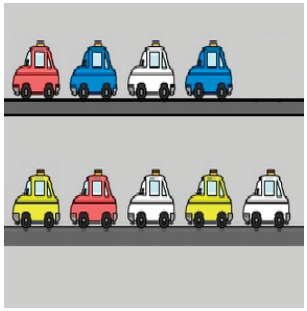

3 There are 4 cars on the upper level and 5 cars on the lower level. How many cars altogether?

A:

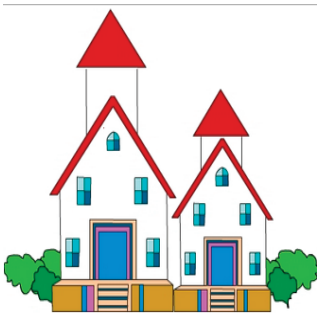

4 There are 5 windows on the left and 5 windows on the right. How many windows altogether?

A:

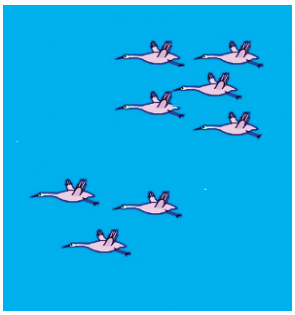

5 There are two groups of birds flying together. Five in one group and three in the other. How many birds are flying together?

A:

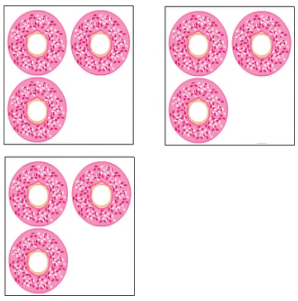

6 Sam bought three boxes of donuts with three donuts in each box. How many donuts did he buy?

A:

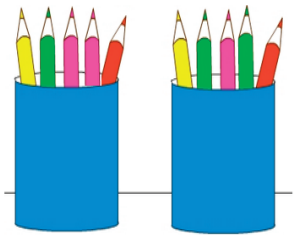

7 On my desk there are two pencil tins. One with five pencils the other with five pencils. How many pencils on my desk?

A:

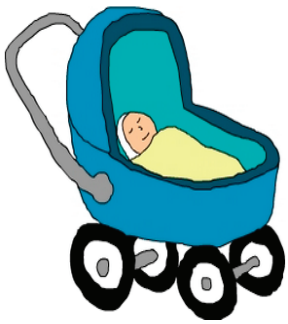

8 The pram has two wheels on the front and two wheels on the back. How many wheels altogether?

A:

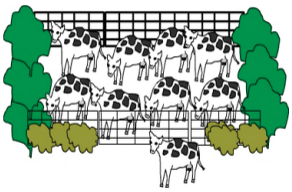

9 There are 8 cows inside the yard and 1 cow outside the yard. How many cows altogether?

A:

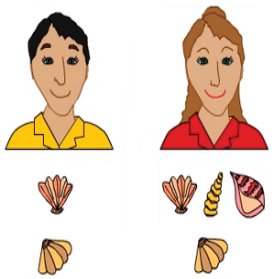

10 Alan collected 2 shells and Mary collected 4. How many shells did they collect altogether?

A:

COPYRIGHT STUDYLADDER