Name:

Share objects between four

Date:

1.

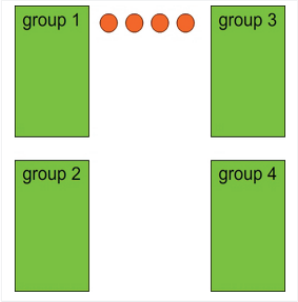

4 dots shared between 4 groups. How many dots in each group?

A: 1

2.

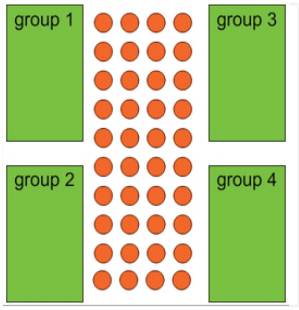

40 dots shared between 4 groups. How many dots in each group?

A: 10

3.

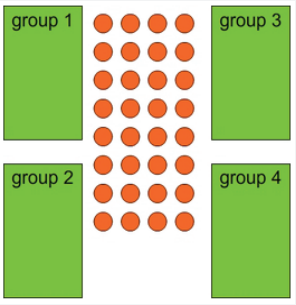

32 dots shared between 4 groups. How many dots in each group?

A: 8

4.

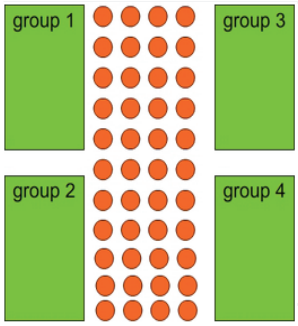

44 dots shared between 4 groups. How many dots in each group?

A: 11

5.

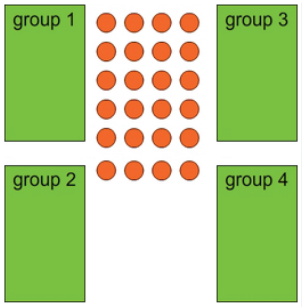

24 dots shared between 4 groups. How many dots in each group?

A: 6

6.

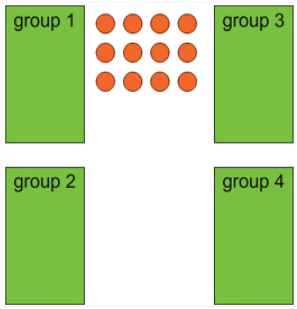

12 dots shared between 4 groups. How many dots in each group?

A: 3

7.

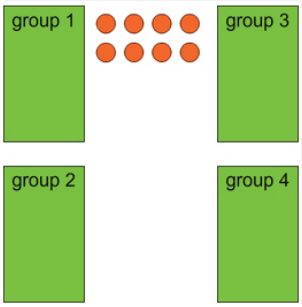

8 dots shared between 4 groups. How many dots in each group?

A: 2

8.

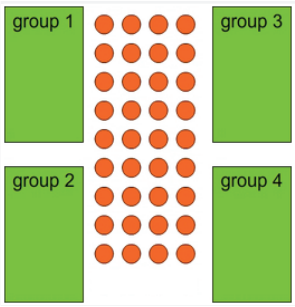

36 dots shared between 4 groups. How many dots in each group?

A: 9

9.

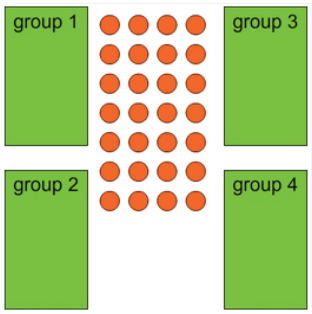

28 dots shared between 4 groups. How many dots in each group?

A: 7

10.

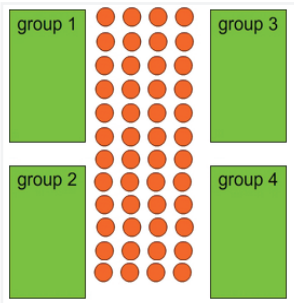

48 dots shared between 4 groups. How many dots in each group?

A: 12

COPYRIGHT STUDYLADDER