Name:

# Multiplying two digit numbers by a one digit number

Date:

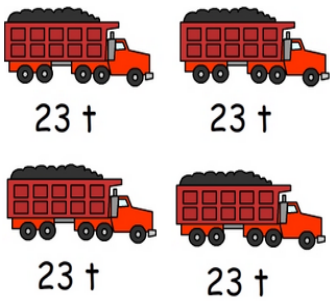

1 Each truck is carrying 23 t of coal. What is the combined weight of coal on all 4 trucks?

A: 92

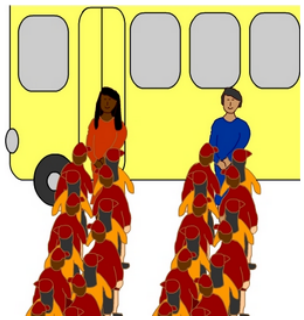

2 6 classes each with 32 students went on an excursion to the rainforest. How many students went on the excursion?

A: 192

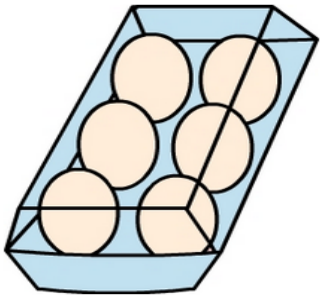

3 Cake makers group make hundreds of cakes to sell at the markets. Part of the ingredients are 67 'half dozen' egg cartons. How many eggs did they buy?

A: 402

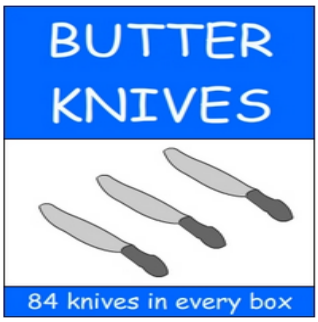

4 Each box contains 84 butter knives. Bree bought 5 boxes of butter knives for her restaurant. How many knives did she buy?

A: 420

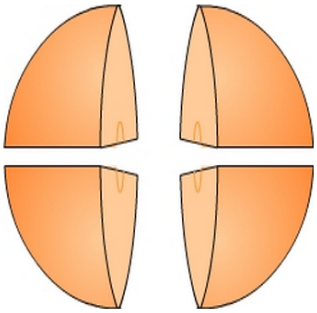

5 74 oranges are cut into quarters. How many quarters are there?

A: 296

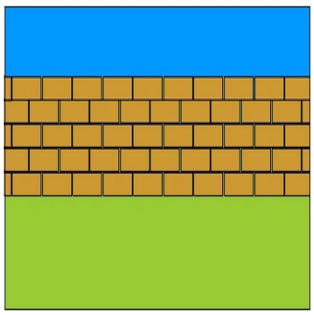

6 Brain used 65 bricks in each row to build a wall. If there are 5 rows of bricks, how many bricks did Brian use altogether?

A: 325

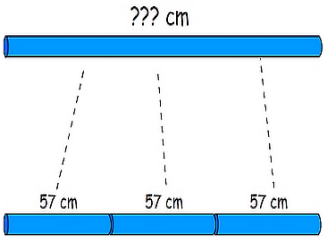

7 A length of pipe is cut into three 57 cm long pieces. What was the length of the pipe before it was cut?

A: 171

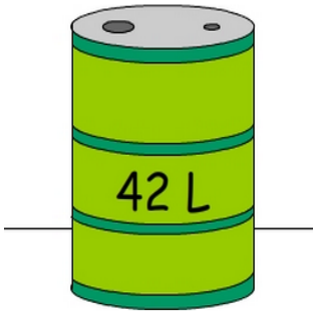

8 Ravi purchased five 42 L drums of oil for his restaurant. How many liters of oil did he buy?

A: 210

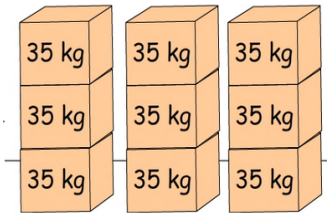

9 Each parcel weighs 35 kg. What's the combined weight of all nine parcels?

A: 315

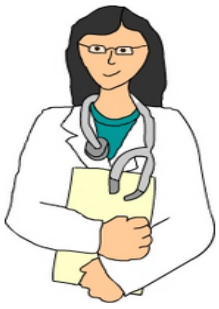

10 Dr Davis earns $64 an hour. How much does she earn for working 9 hours?

A: 576

COPYRIGHT STUDYLADDER